basic education

Department:
Basic Education
REPUBLIC OF SOUTH AFRICA

SENIOR CERTIFICATE EXAMINATIONS/ NATIONAL SENIOR CERTIFICATE EXAMINATIONS

MATHEMATICAL LITERACY P2

ADDENDUM

MAY/JUNE 2024

This addendum consists of 7 pages with 6 annexures.

Copyright reserved

ANNEXURE A
QUESTION 2.1

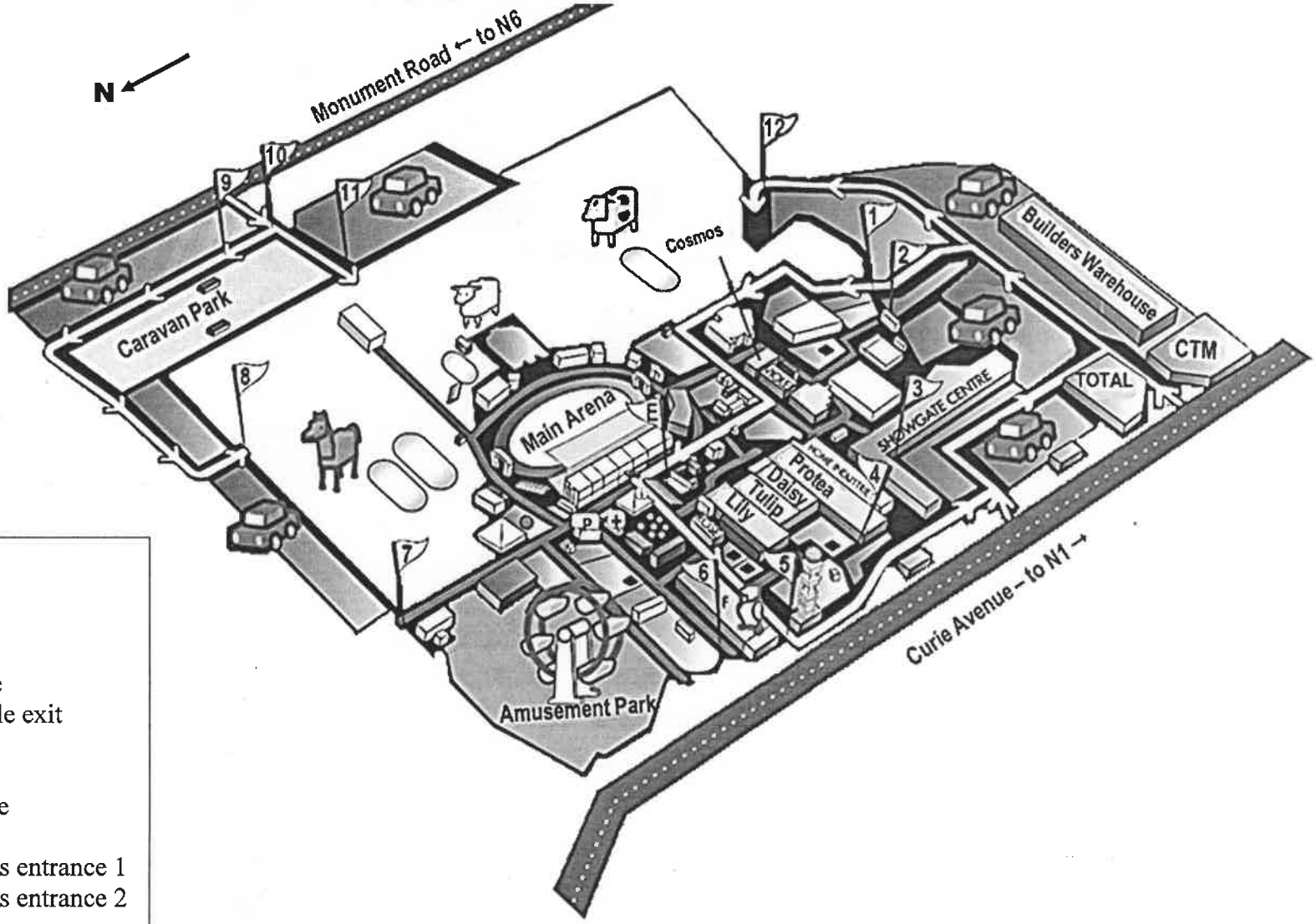

SITE MAP OF THE BLOEM AGRICULTURAL SHOW AND THE ENTRANCE GATES TO THE SHOWGROUNDS

KEY	
P	Police
+	First aid
	Public parking area
	Horses
	Sheep, goats and pigs (Small livestock)
	Cattle
E	Main entertainment area
	The position and number of the gates

GATES
1 Vehicle entrance
2 Main public entrance
3 Showgate public entrance
4 Devil's Fork Factory public entrance
5 Vodacom public entrance and vehicle exit
6 Police gate (no entrance)
7 Railway public entrance
8 Horses vehicle and breeders entrance
9 Caravan park and vehicle entrance
10 Small livestock vehicle and breeders entrance 1
11 Small livestock vehicle and breeders entrance 2
12 Cattle vehicle and breeders entrance

ANNEXURE B

QUESTION 2.2

COLUMN A: INSTRUCTIONS	COLUMN B: PICTURES
2.2.1 **Assemble the wheel caps** Fasten the hubs to the rims and then insert the decorative cover into the wheel cover.	A 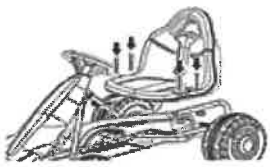
2.2.2 **Attach the frame tubing to the pedal mechanism** Attach the frame tubing to the pedal mechanism and secure.	B 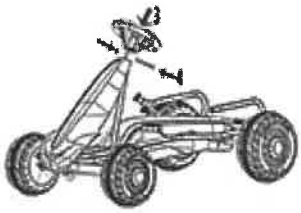
2.2.3 **Assemble the steering mechanism** Insert the steering rod through the hole at the bottom of the frame and into the central hole of the bracket.	C 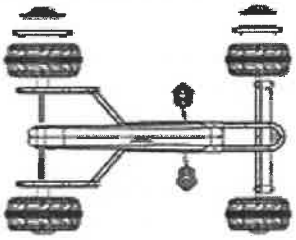
2.2.4 **Assemble the front panel and steering wheel** Insert the steering wheel into the steering rod. Then affix, tightening the locknut.	D 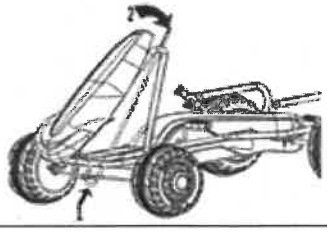
2.2.5 **Assemble the seat** Fasten the seat on the body with four bolts, washers and nuts.	E 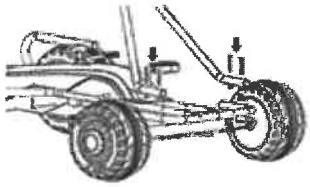

[Adapted from Kogan-Kids-Pedal-Go-Kart-KAPDGKRTBLA-Manual]

ANNEXURE C

QUESTION 3.2

ONE OF THE FOUR EQUAL VIEWS OF SECTION A	RECTANGULAR-BASED COMPOST BOX SHOWING THREE LINKED SECTIONS (A, B and C) WITH PANEL BOARDS
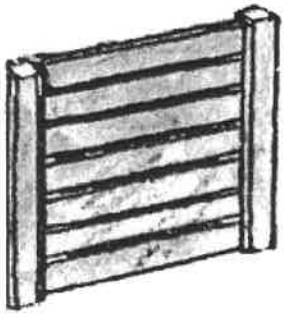	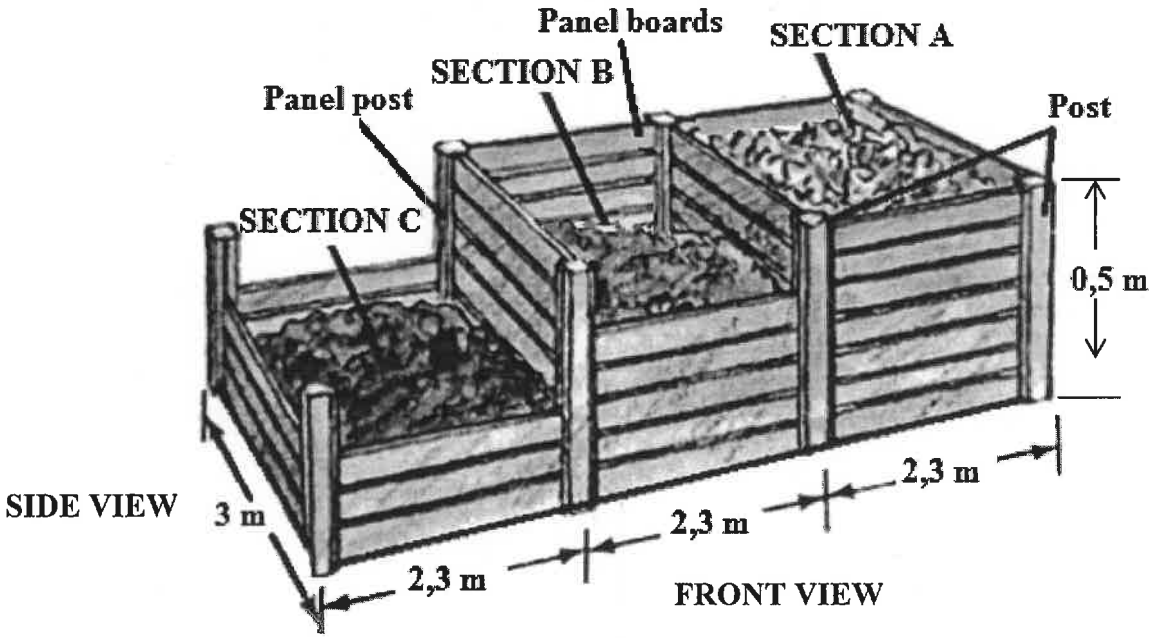

ANNEXURE D

QUESTION 4.1

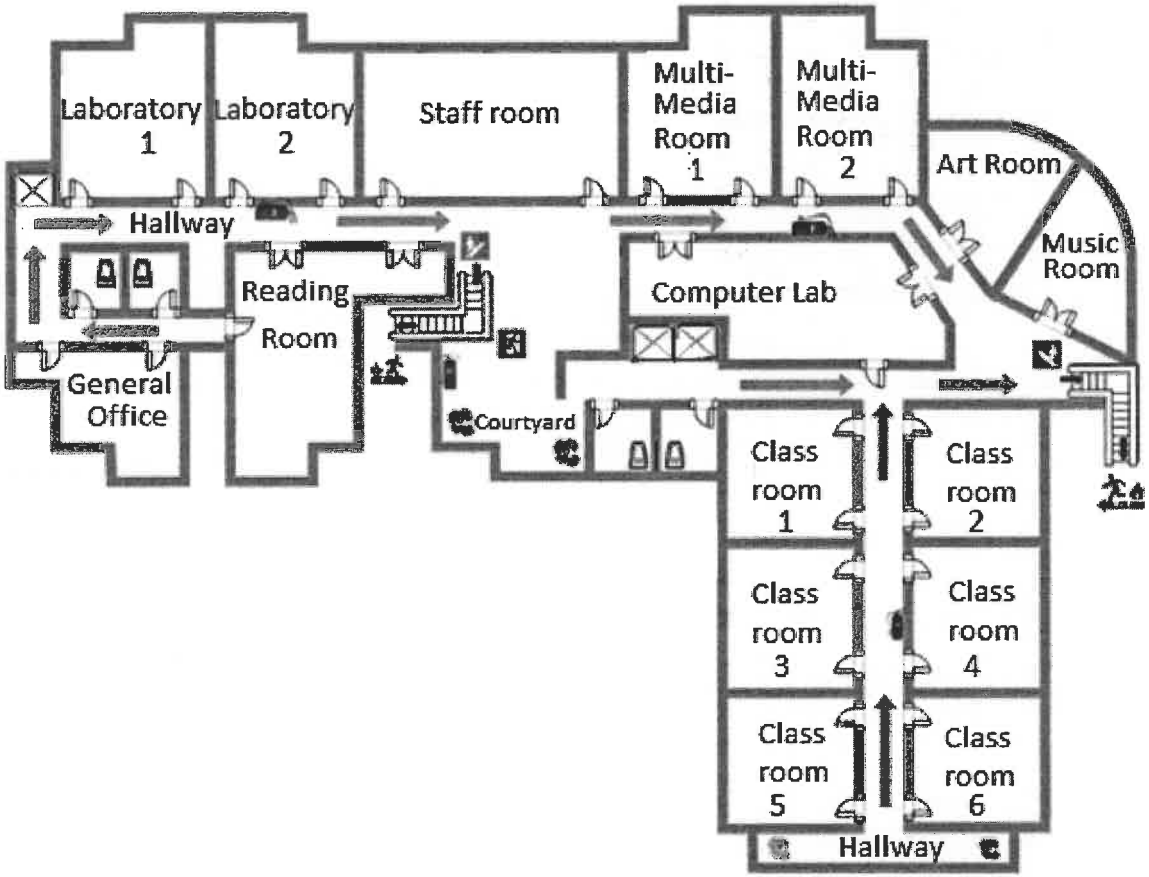

LAYOUT PLAN OF THE SCHOOL BUILDING

KEY	
EXPLANATION	**SYMBOL**
Door, single	
Door, double	
Exit to use in case of fire	
Stairs	
Fire extinguisher	
Hallway direction to follow in case of evacuation	

[Source: www.edrawsoft.com/template-school-layout.html]

ANNEXURE E

QUESTION 4.2

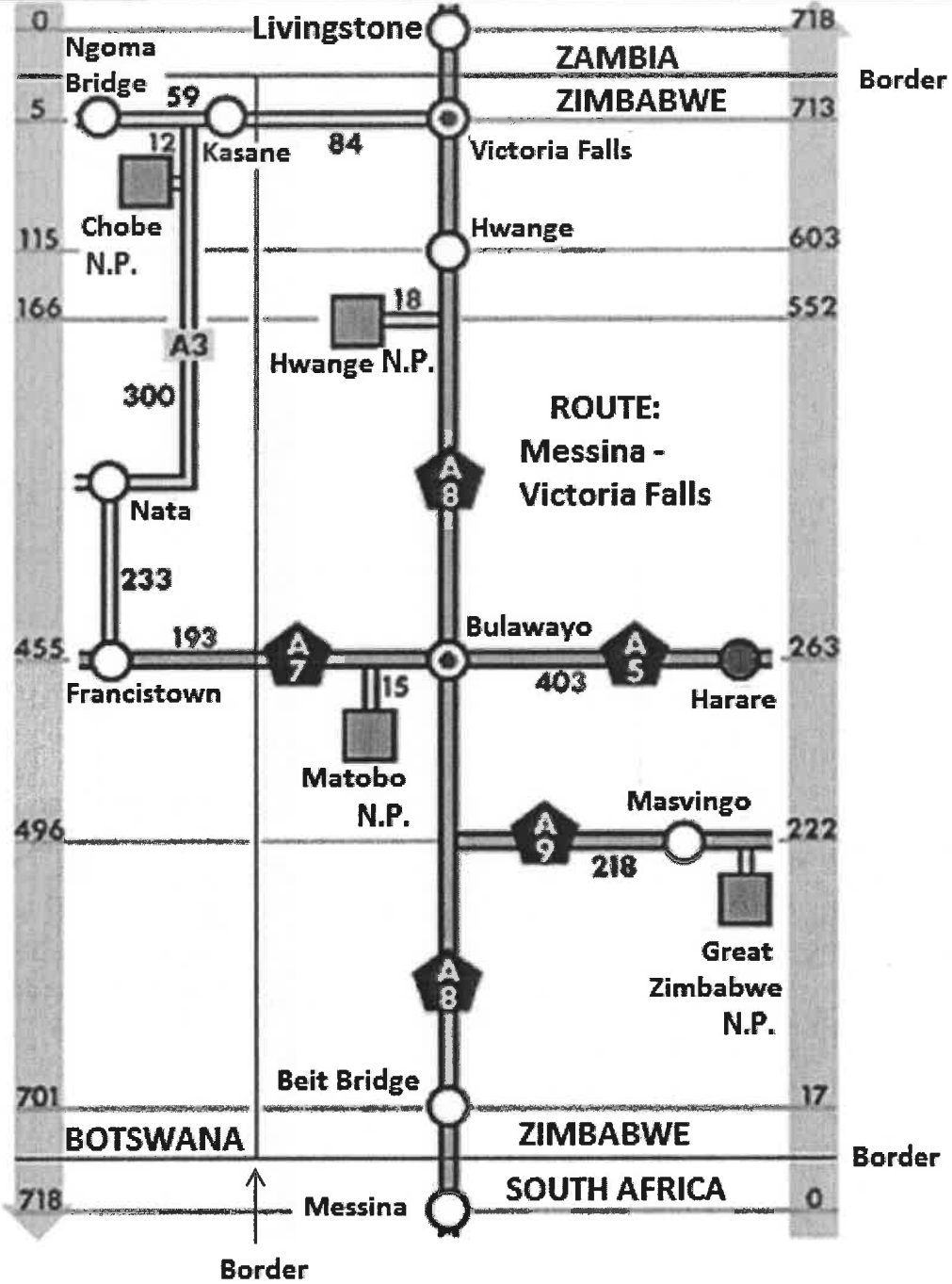

STRIP MAP OF ROADS CONNECTING ZAMBIA AND SOUTH AFRICA

KEY:

National road	=	A 9	**SOUTH AFRICA**	=	Country
National road(Botswana)	=	A3	**Harare**	=	Town/City
National park (N.P.)	=				

ANNEXURE F

QUESTION 5.1

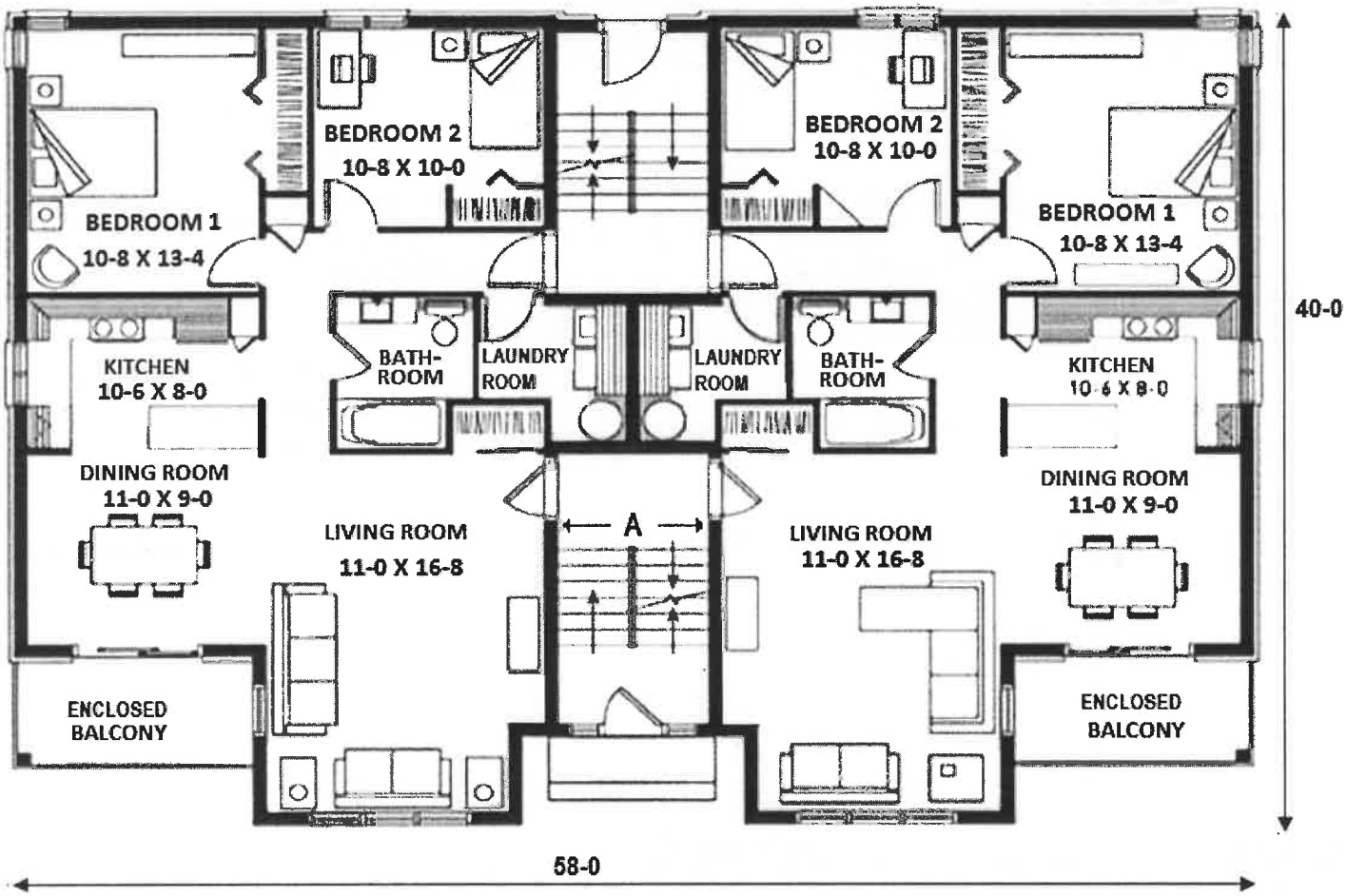

LAYOUT PLAN OF THE GROUND FLOOR OF THE FOUR-STOREY BUILDING SHOWING TWO APARTMENTS

KEY:	
	Window
	Door
	Sliding door
	Wardrobe/ Cabinet/Storage space
	Stairs
	Brick wall 2 feet thick

NOTE: 58-0 means 58 feet
10-8 means 10 feet and 8 inches
All dimensions inside the building are given as length × width.

Copyright reserved